ECE317

HW #2

1)

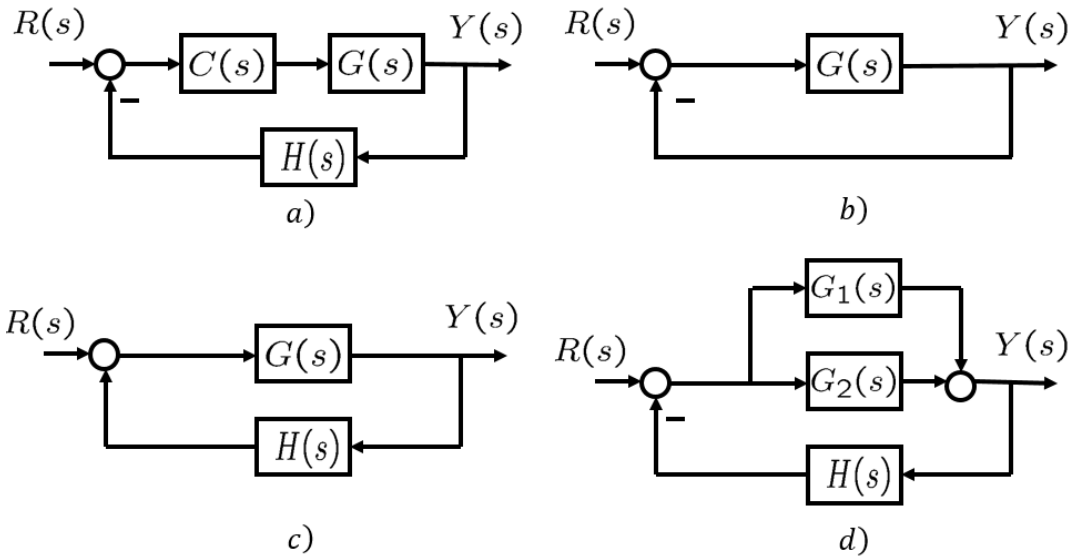

Compute transfer functions from $R(s)$ to $Y(s)$ for each of the following four block diagrams:

2) Compute transfer functions from $R(s)$ to $Y(s)$ and also from $D(s)$ to $Y(s)$ for the following three block diagrams:

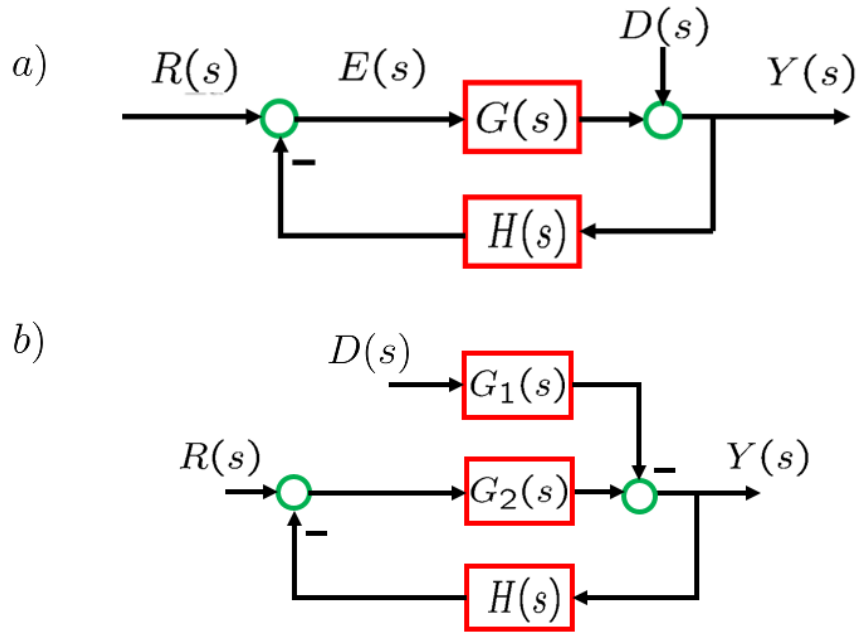

c)

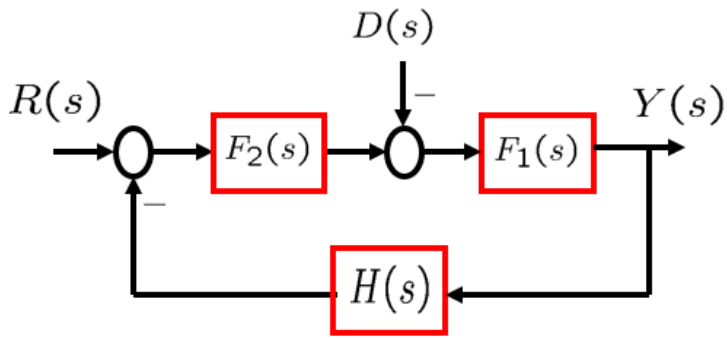